# Diagrammatic Test 2

## Questions Booklet

## Instructions

This diagrammatic reasoning test comprises **20 questions**. You will have **18 minutes** in which to correctly answer as many as you can.

Each question contains a process with an input diagram, one or more 'operators', and an output diagram. The effect of the operators is described in the key to each question. Your task is to study the process and decide which of the options given best answers the question.

You will have to work quickly and accurately to perform well in this test. If you don't know the answer to a question, leave it and come back to it if you have time. You may click Back and Next during the test to review or skip questions.

You can submit your test at any time. If the time limit is up before you click submit the test will automatically be submitted with the answers you have selected. It is recommended to keep working until the time limit is up.

Try to find a time and place where you will not be interrupted during the test. **The test will start on the next page.**

AssessmentDay
Practice Aptitude Tests

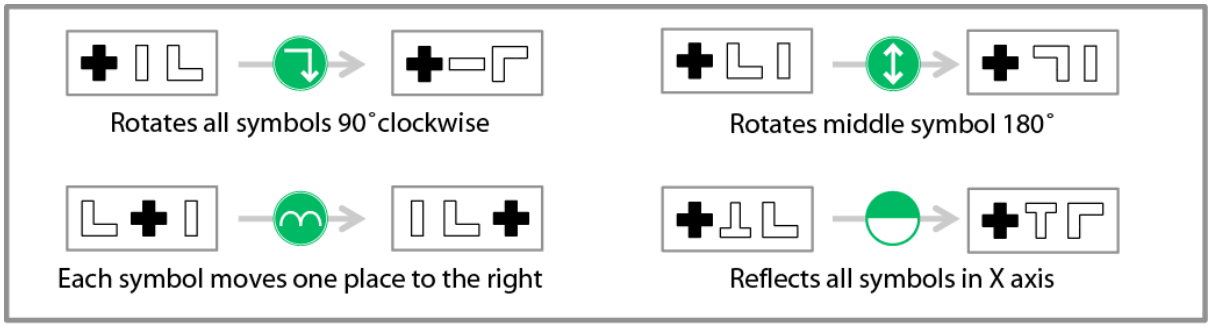


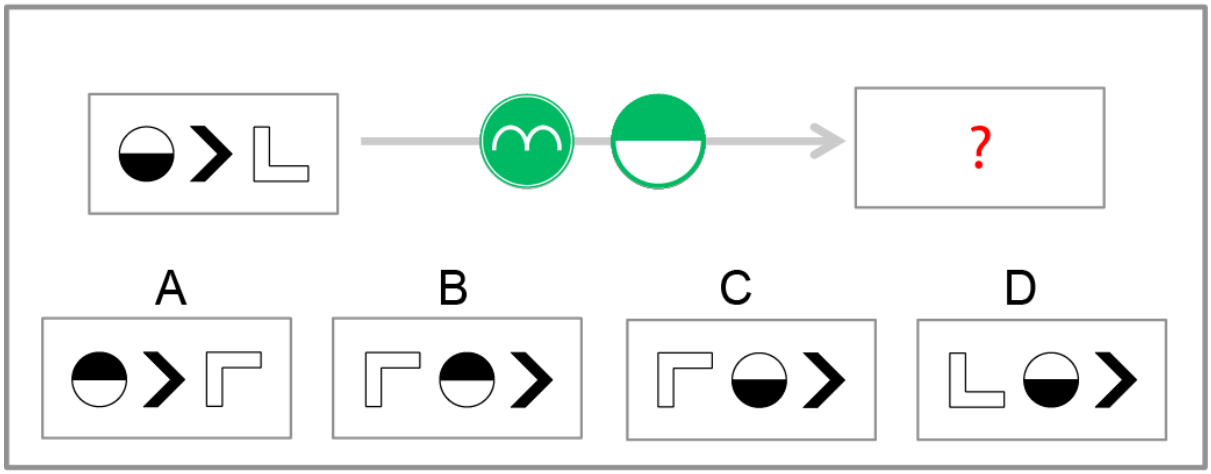


**Q1** Which diagram replaces the question mark?

(A)
(B)
(C)
(D)

For personal use only. Unauthorised copying or distribution in printed, electronic, or any other form in whole or in part, is prohibited without prior written permission from AssessmentDay.
PROTECTED BY COPYSCAPE DO NOT COPY

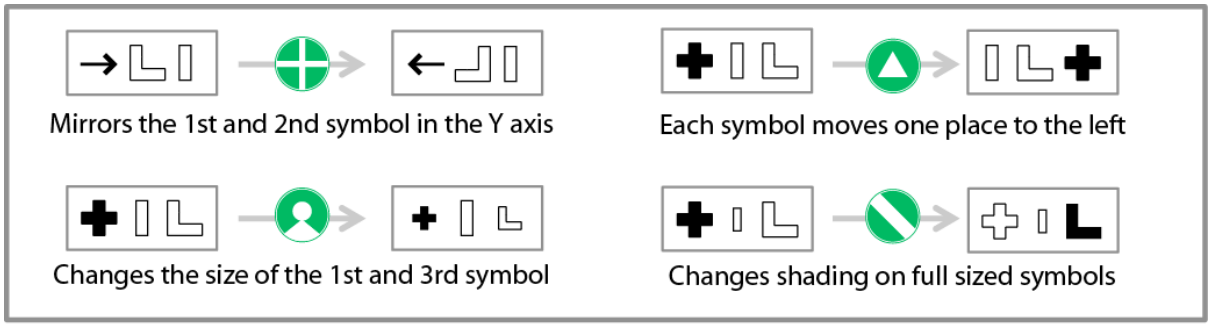


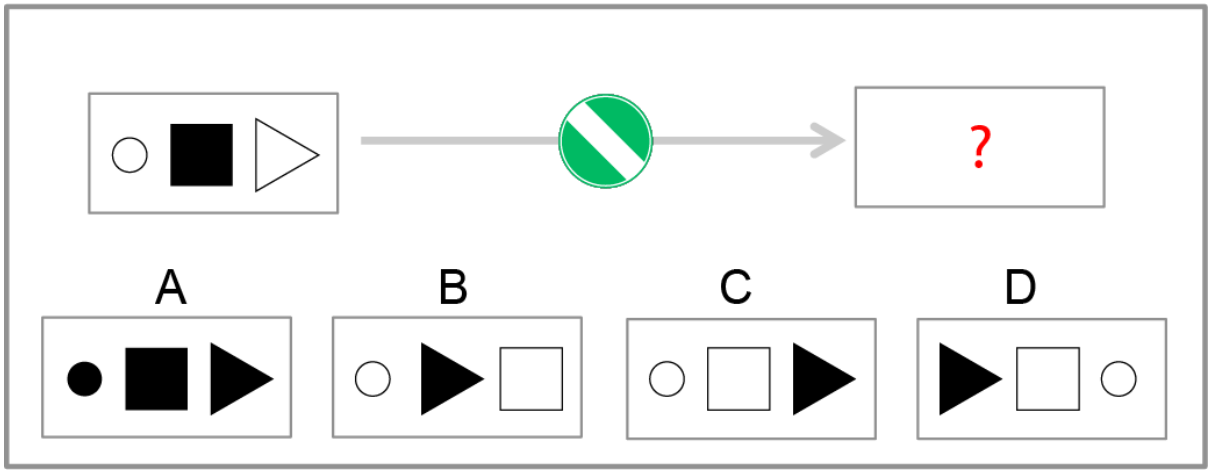


**Q2** Which diagram replaces the question mark?

(A)
(B)
(C)
(D)

For personal use only. Unauthorised copying or distribution in printed, electronic, or any other form in whole or in part, is prohibited without prior written permission from AssessmentDay.
PROTECTED BY COPYSCAPE DO NOT COPY

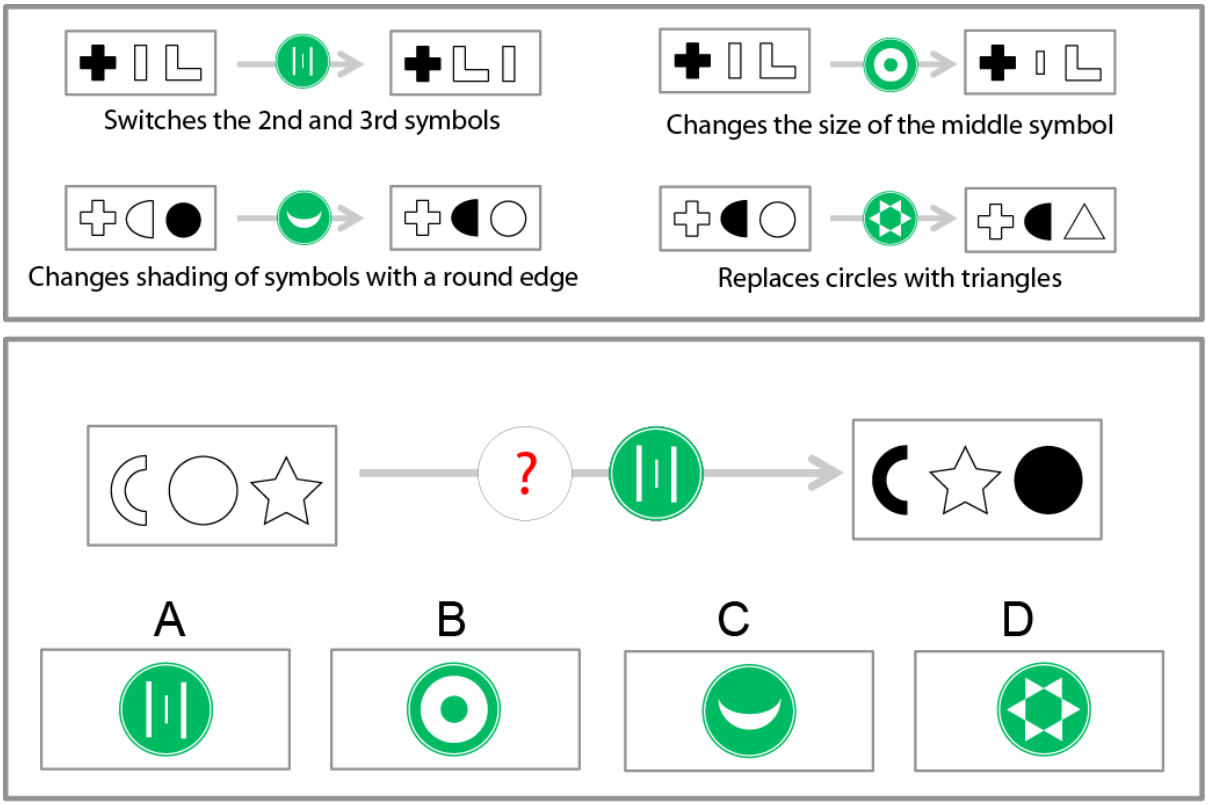


**Q3** Which operator replaces the question mark?

(A)
(B)
(C)
(D)

For personal use only. Unauthorised copying or distribution in printed, electronic, or any other form in whole or in part, is prohibited without prior written permission from AssessmentDay.
PROTECTED BY COPYSCAPE DO NOT COPY

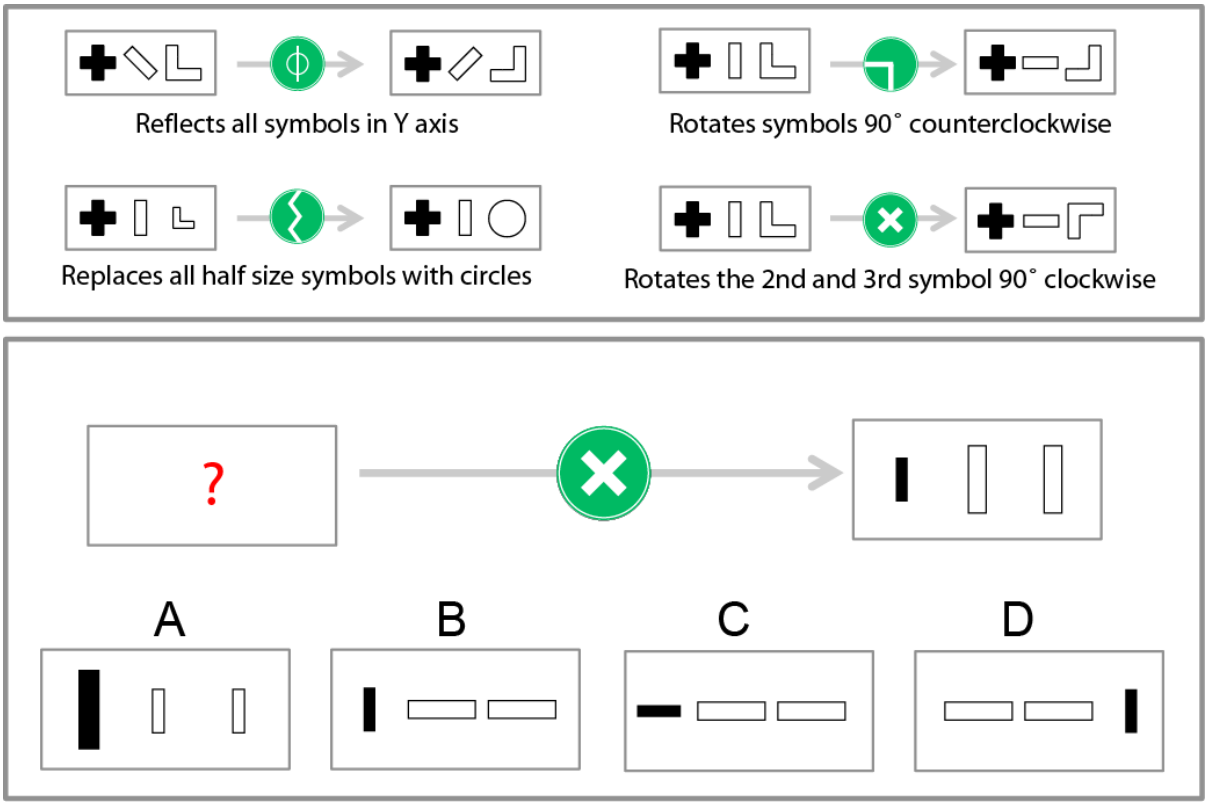


**Q4**

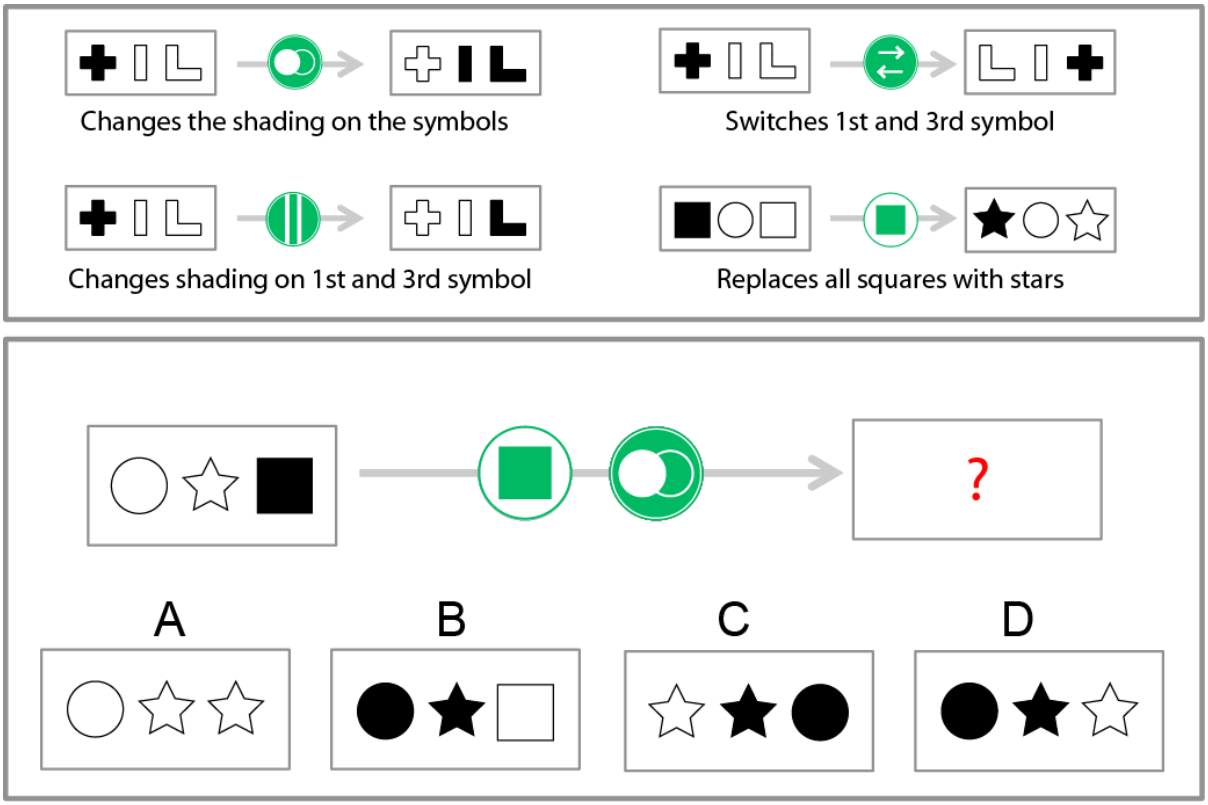

Which diagram replaces the question mark?

(A)
(B)
(C)
(D)

For personal use only. Unauthorised copying or distribution in printed, electronic, or any other form in whole or in part, is prohibited without prior written permission from AssessmentDay.
PROTECTED BY COPYSCAPE DO NOT COPY

**Q5**

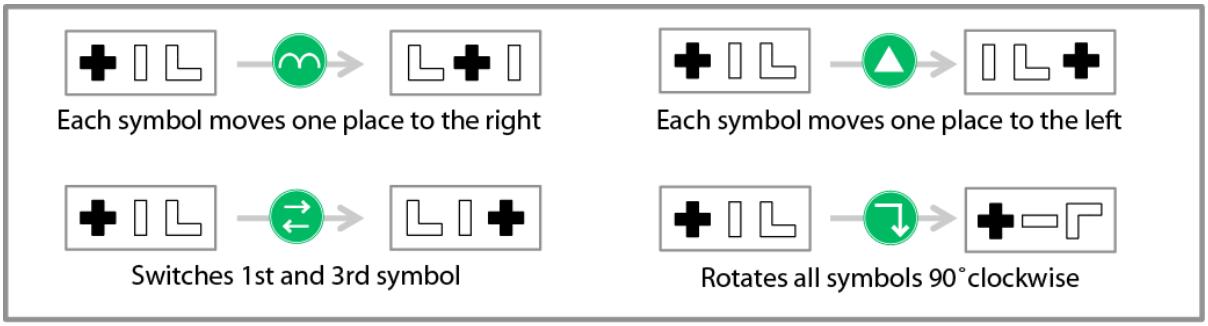

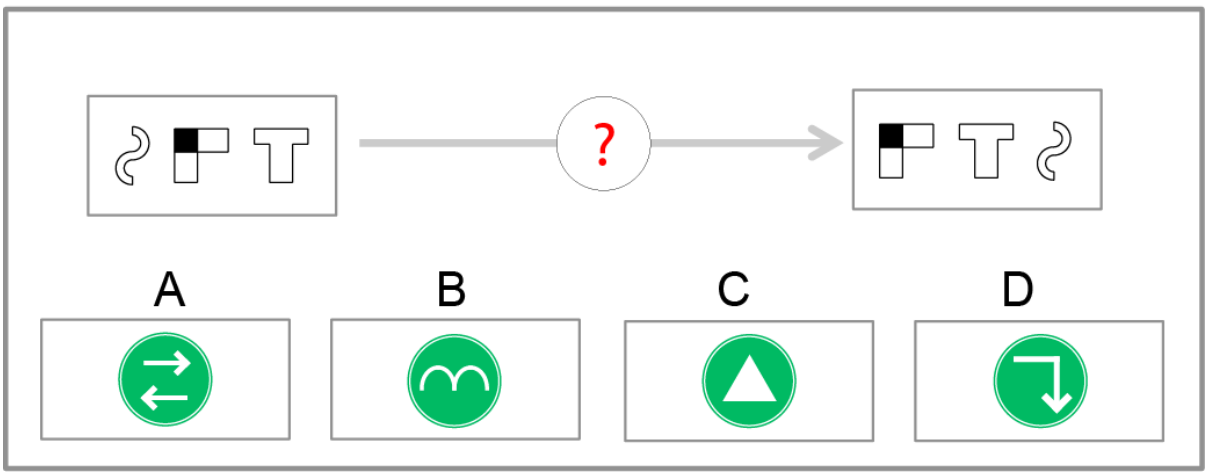

Which diagram replaces the question mark?

(A)
(B)
(C)
(D)

For personal use only. Unauthorised copying or distribution in printed, electronic, or any other form in whole or in part, is prohibited without prior written permission from AssessmentDay.
PROTECTED BY COPYSCAPE DO NOT COPY

**Q6**

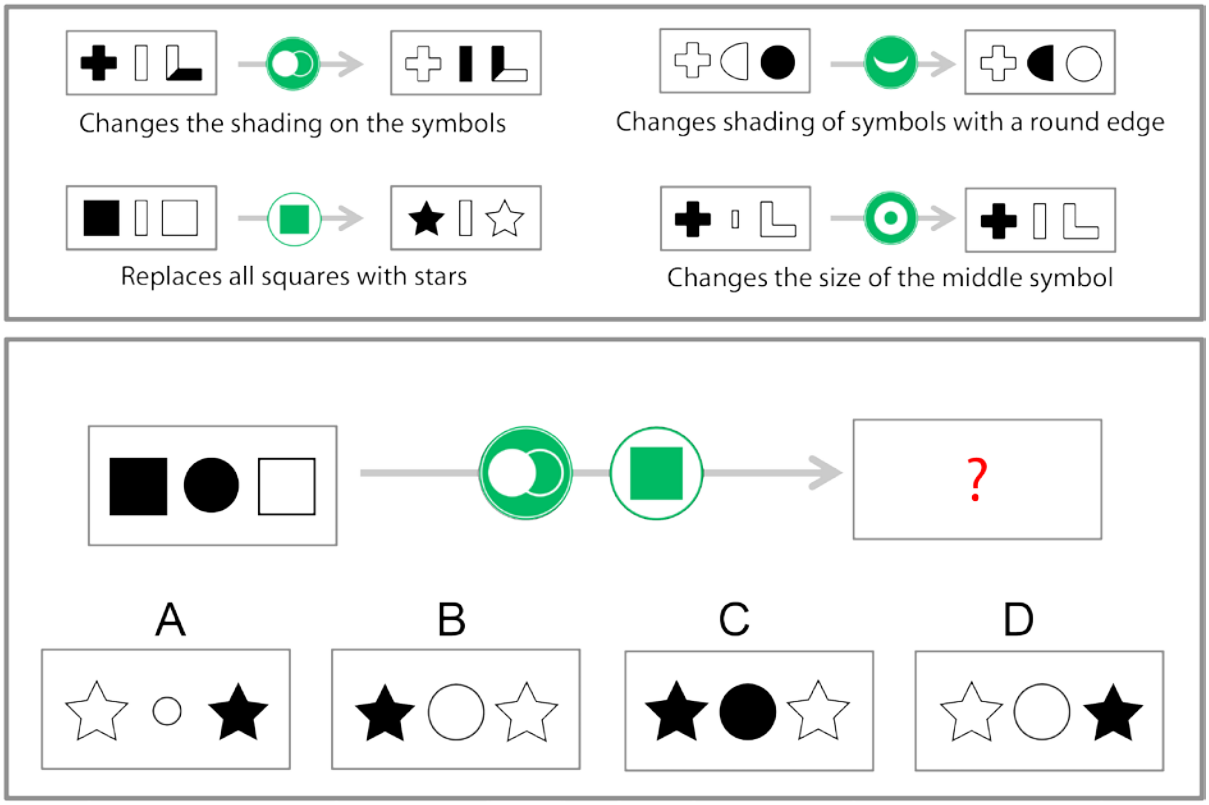

Which operator replaces the question mark?

(A)
(B)
(C)
(D)

For personal use only. Unauthorised copying or distribution in printed, electronic, or any other form in whole or in part, is prohibited without prior written permission from AssessmentDay.
PROTECTED BY COPYSCAPE DO NOT COPY

**Q7**

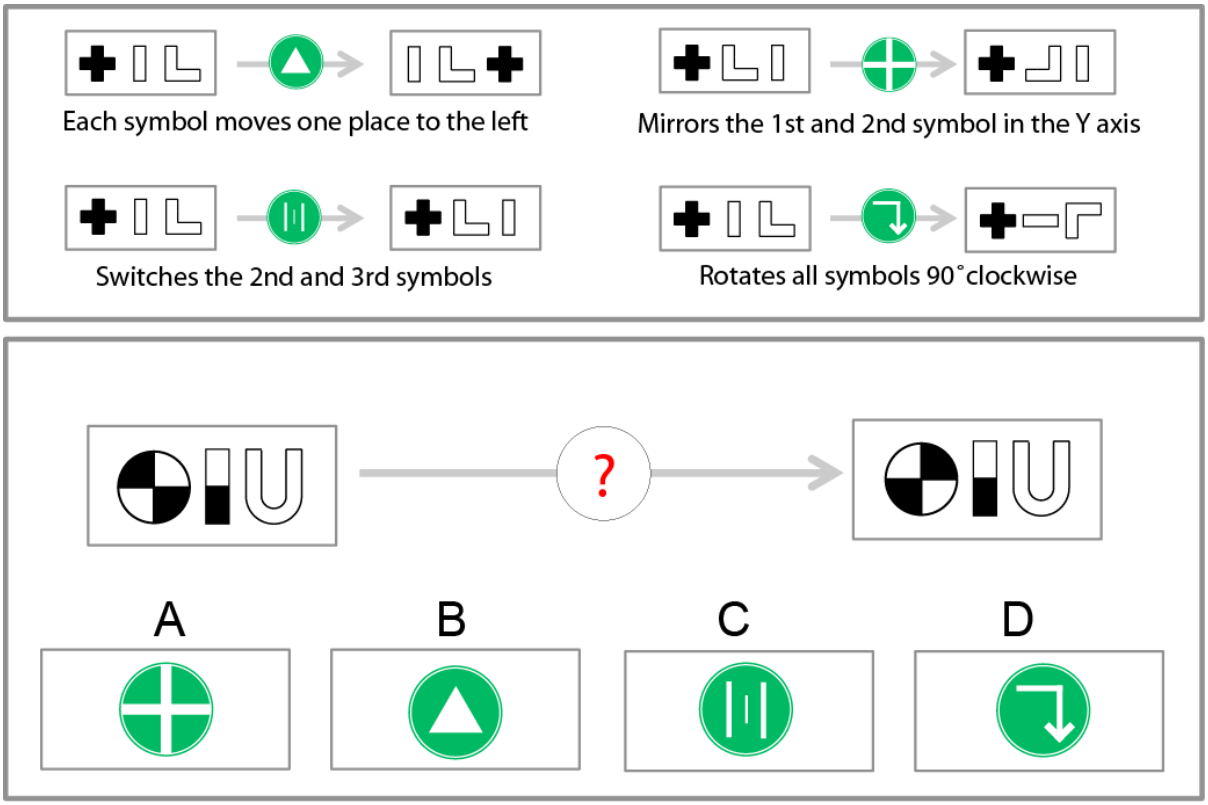

Which diagram replaces the question mark?

(A)
(B)
(C)
(D)

For personal use only. Unauthorised copying or distribution in printed, electronic, or any other form in whole or in part, is prohibited without prior written permission from AssessmentDay.
PROTECTED BY COPYSCAPE DO NOT COPY

**Q8**

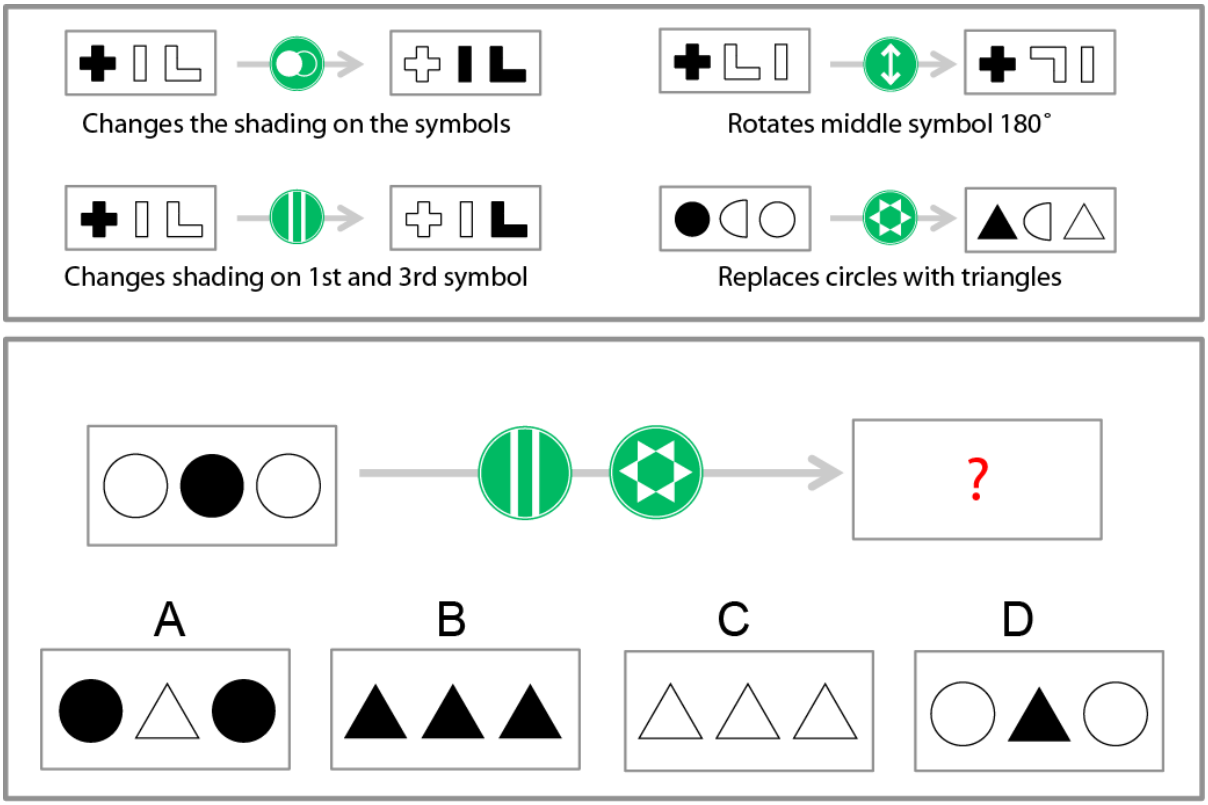

Which operator replaces the question mark?

(A)
(B)
(C)
(D)

For personal use only. Unauthorised copying or distribution in printed, electronic, or any other form in whole or in part, is prohibited without prior written permission from AssessmentDay.
PROTECTED BY COPYSCAPE DO NOT COPY

**Q9**

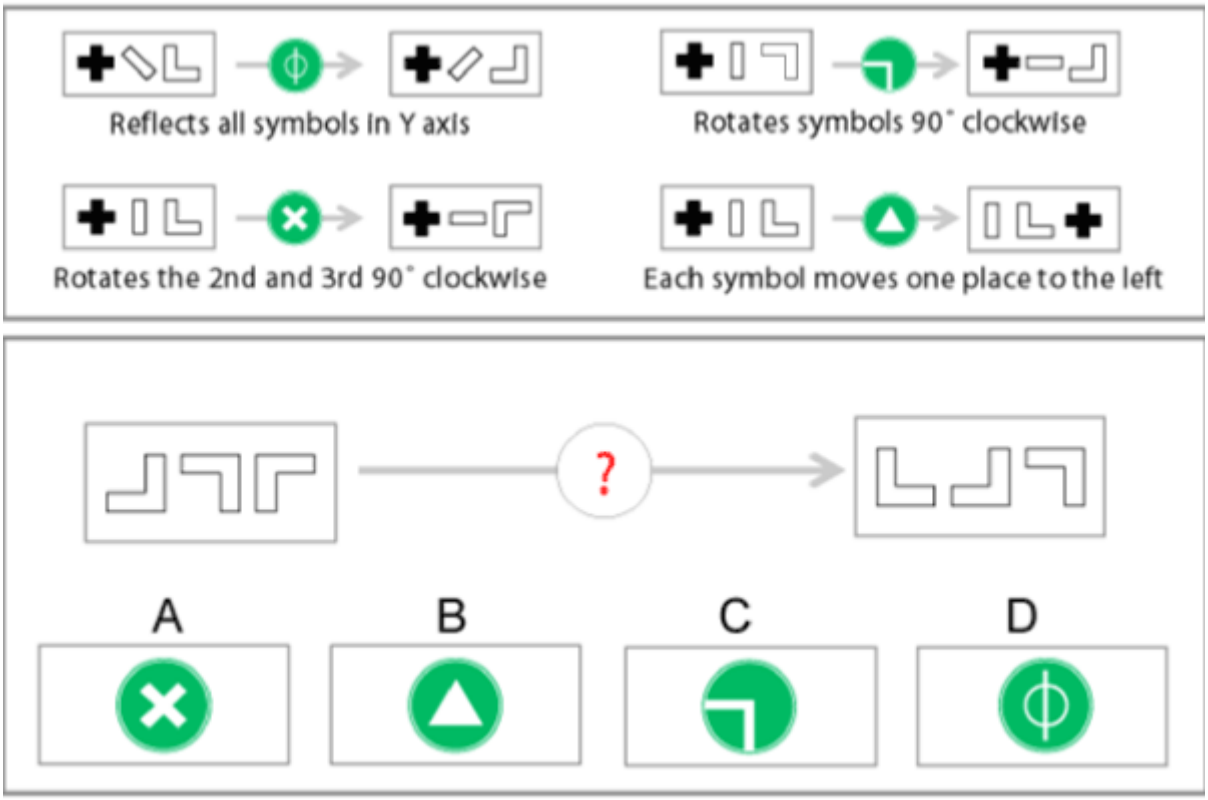

Which diagram replaces the question mark?

(A)
(B)
(C)
(D)

For personal use only. Unauthorised copying or distribution in printed, electronic, or any other form in whole or in part, is prohibited without prior written permission from AssessmentDay.
PROTECTED BY COPYSCAPE DO NOT COPY

**Q10**

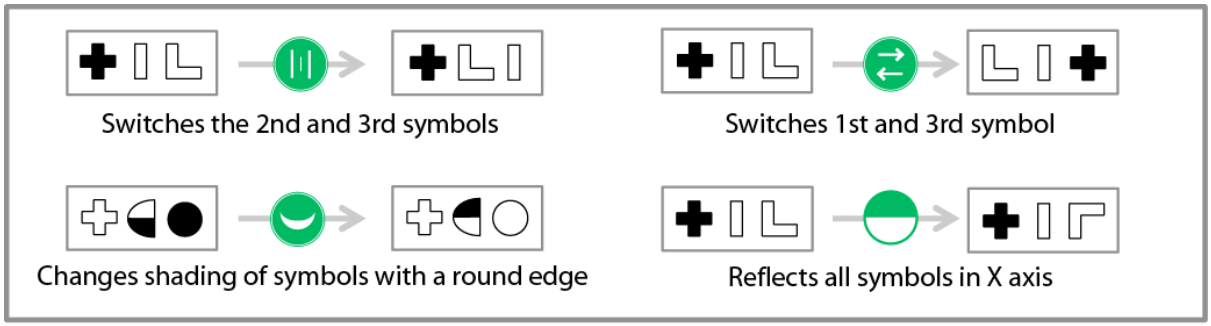

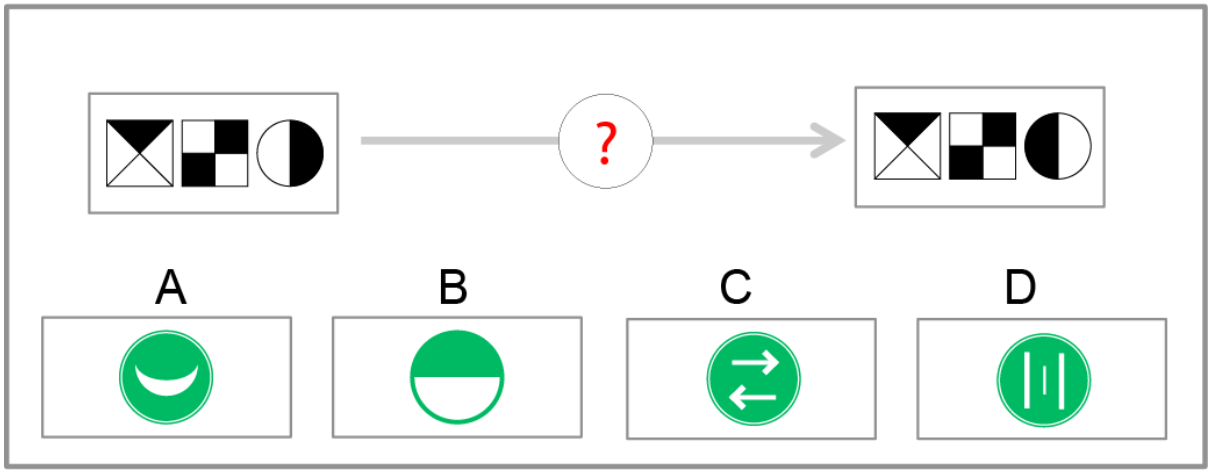

Which operator replaces the question mark?

(A)
(B)
(C)
(D)

For personal use only. Unauthorised copying or distribution in printed, electronic, or any other form in whole or in part, is prohibited without prior written permission from AssessmentDay.
PROTECTED BY COPYSCAPE DO NOT COPY

**Q11**

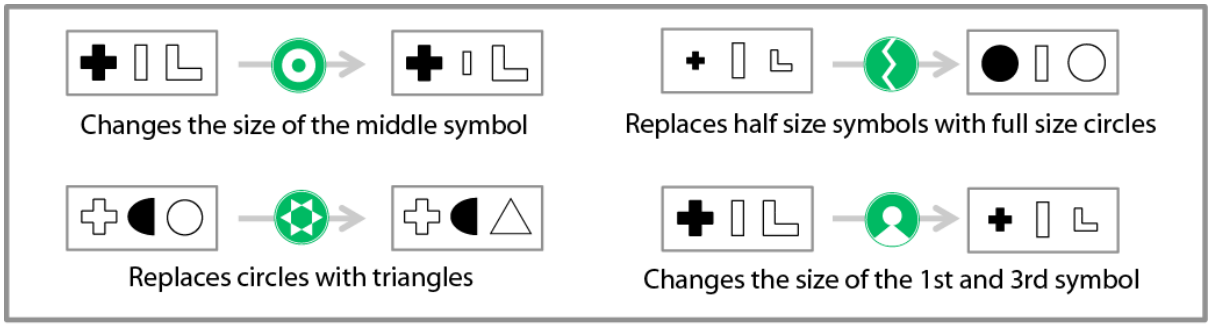

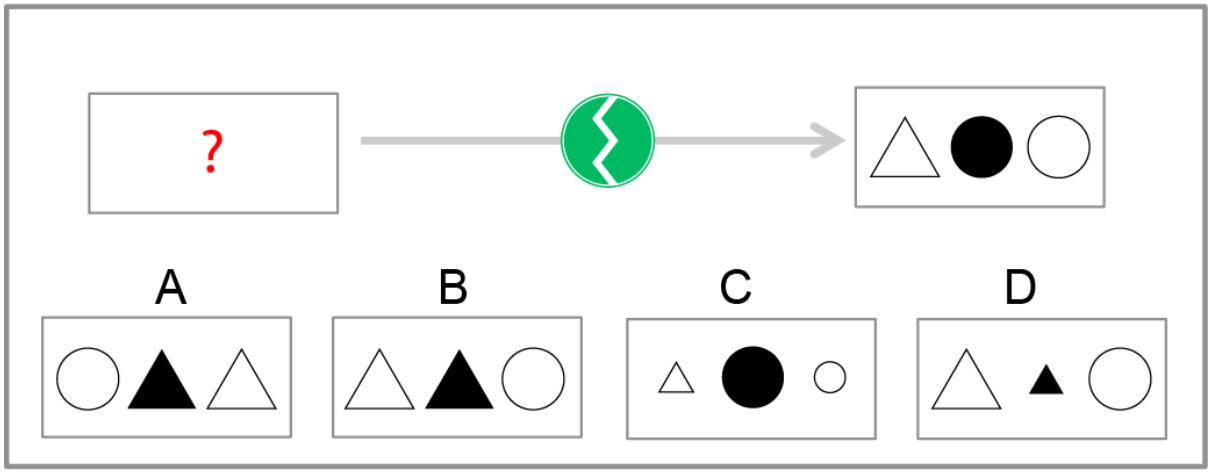

Which operator replaces the question mark?

(A)
(B)
(C)
(D)

For personal use only. Unauthorised copying or distribution in printed, electronic, or any other form in whole or in part, is prohibited without prior written permission from AssessmentDay.
PROTECTED BY COPYSCAPE DO NOT COPY

**Q12**

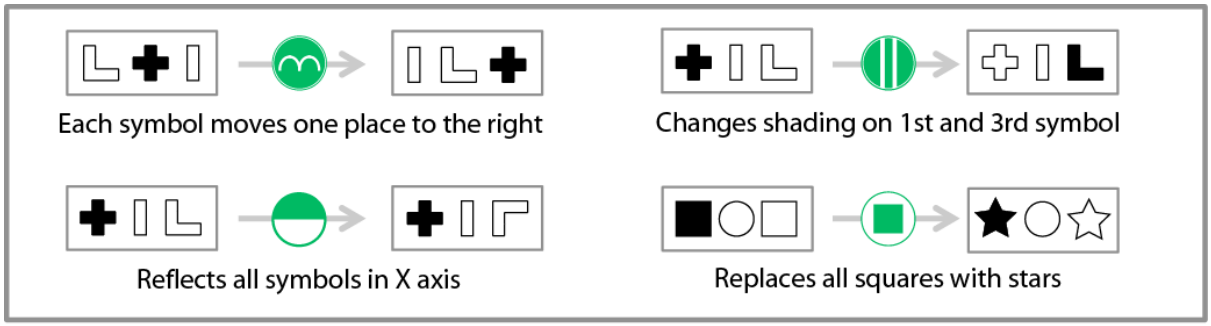

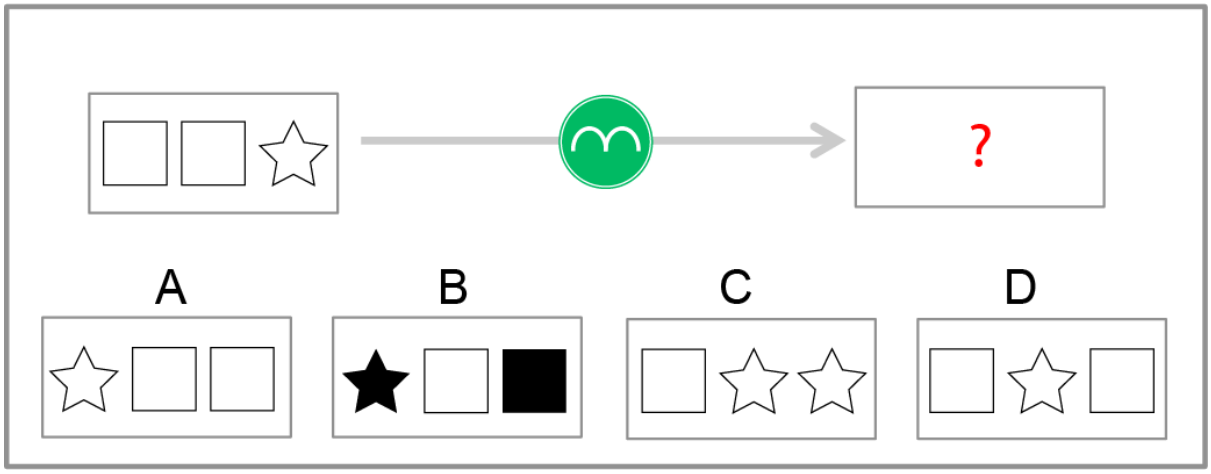

Which diagram replaces the question mark?

(A)
(B)
(C)
(D)

For personal use only. Unauthorised copying or distribution in printed, electronic, or any other form in whole or in part, is prohibited without prior written permission from AssessmentDay.
PROTECTED BY COPYSCAPE DO NOT COPY

**Q13**

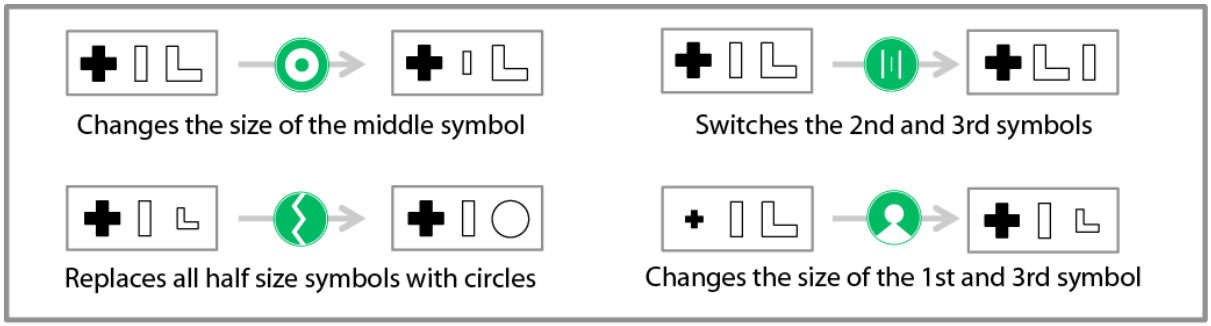

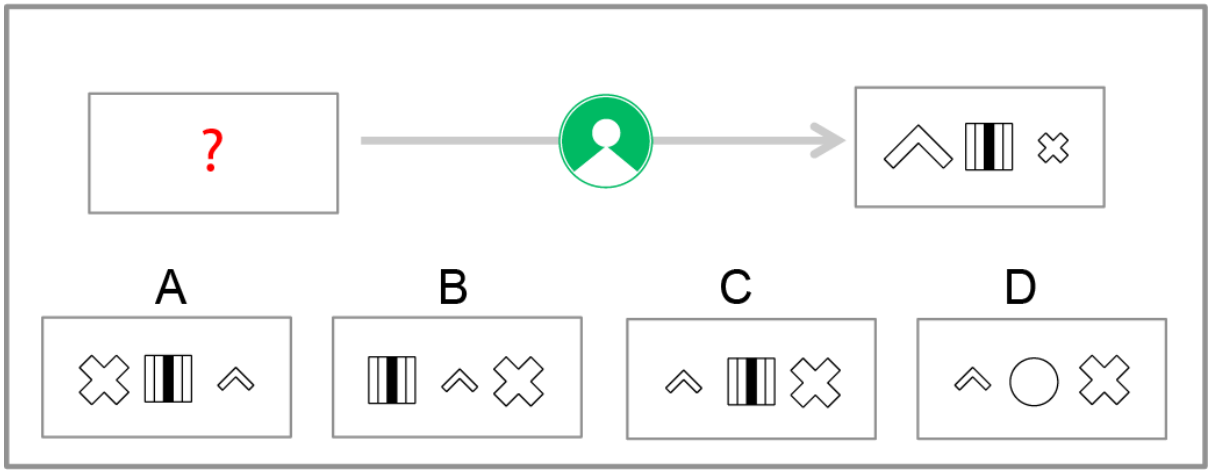

Which diagram replaces the question mark?

(A)
(B)
(C)
(D)

For personal use only. Unauthorised copying or distribution in printed, electronic, or any other form in whole or in part, is prohibited without prior written permission from AssessmentDay.
PROTECTED BY COPYSCAPE DO NOT COPY

**Q14**

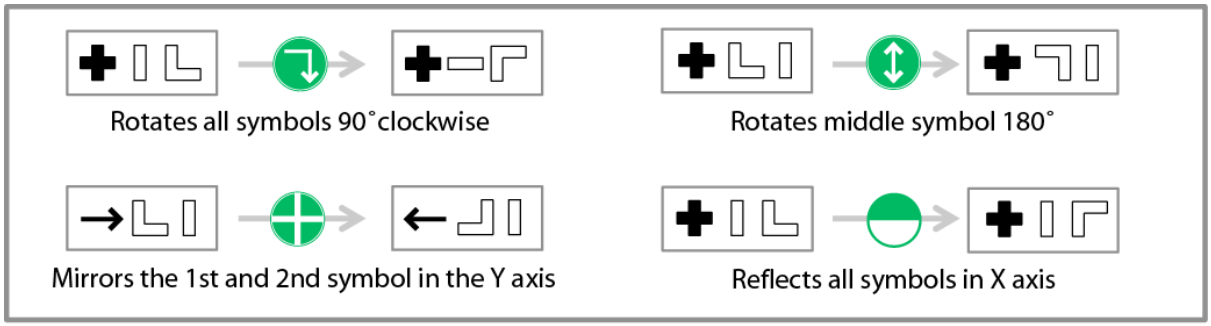

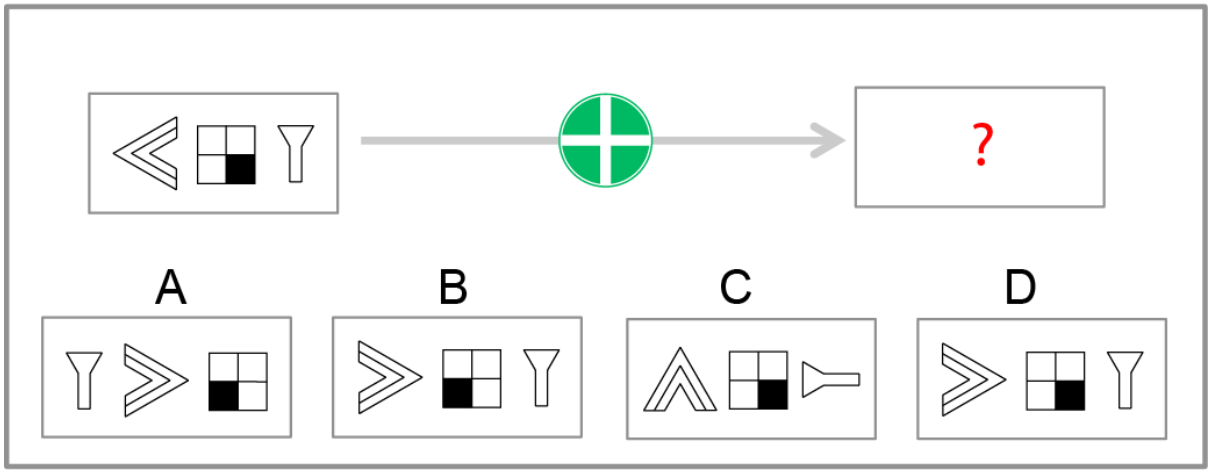

Which diagram replaces the question mark?

(A)
(B)
(C)
(D)

For personal use only. Unauthorised copying or distribution in printed, electronic, or any other form in whole or in part, is prohibited without prior written permission from AssessmentDay.
PROTECTED BY COPYSCAPE DO NOT COPY

**Q15**

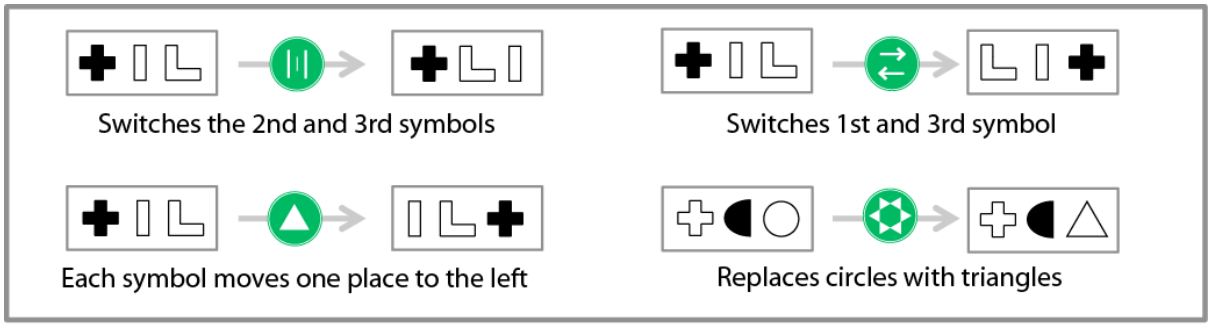

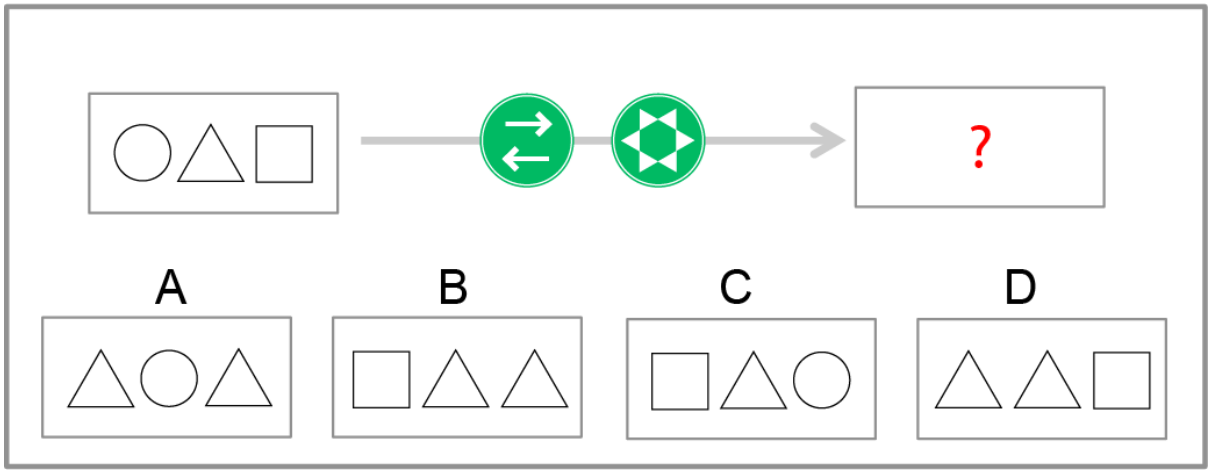

Which diagram replaces the question mark?

(A)
(B)
(C)
(D)

For personal use only. Unauthorised copying or distribution in printed, electronic, or any other form in whole or in part, is prohibited without prior written permission from AssessmentDay.
PROTECTED BY COPYSCAPE DO NOT COPY

**Q16**

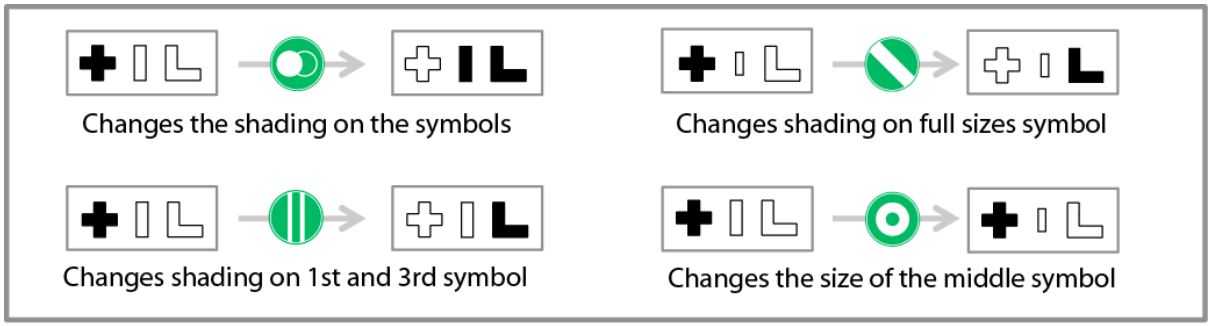

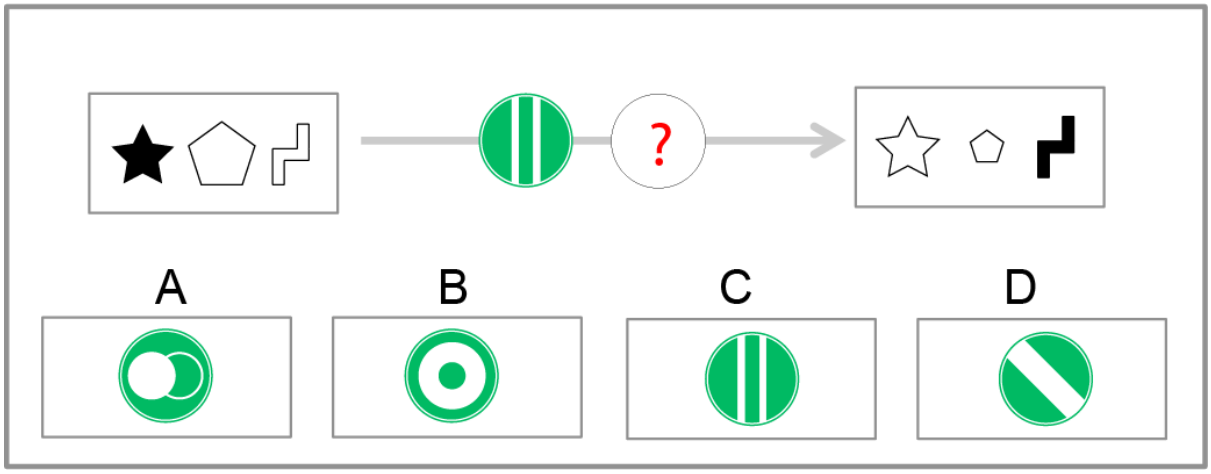

Which diagram replaces the question mark?

(A)
(B)
(C)
(D)

For personal use only. Unauthorised copying or distribution in printed, electronic, or any other form in whole or in part, is prohibited without prior written permission from AssessmentDay.
PROTECTED BY COPYSCAPE DO NOT COPY

**Q17**

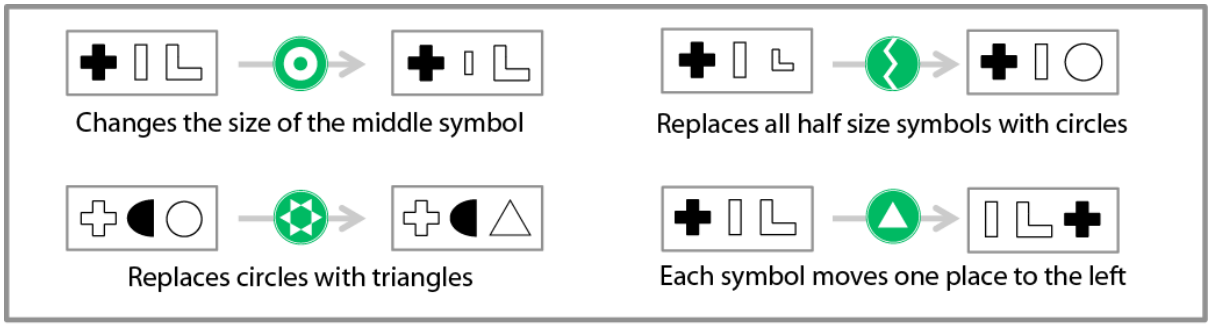

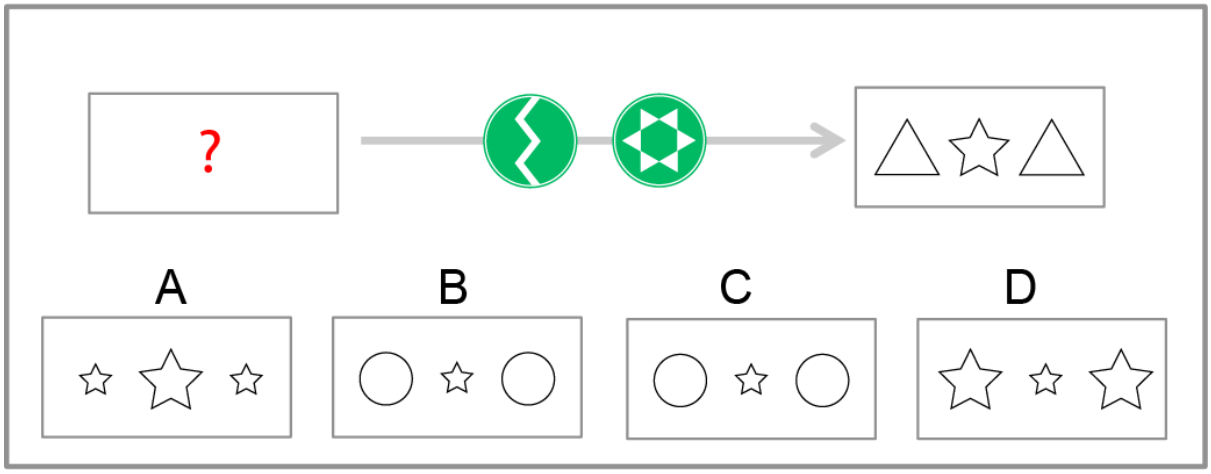

Which operator replaces the question mark?

(A)
(B)
(C)
(D)

For personal use only. Unauthorised copying or distribution in printed, electronic, or any other form in whole or in part, is prohibited without prior written permission from AssessmentDay.
PROTECTED BY COPYSCAPE DO NOT COPY

**Q18**

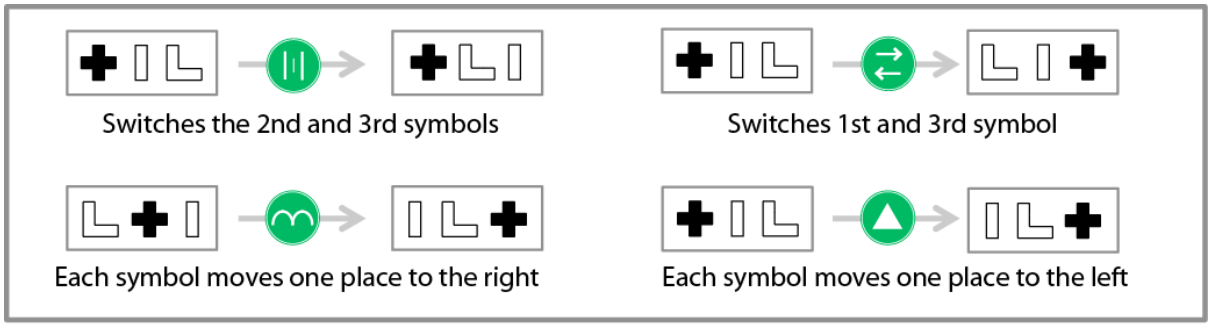

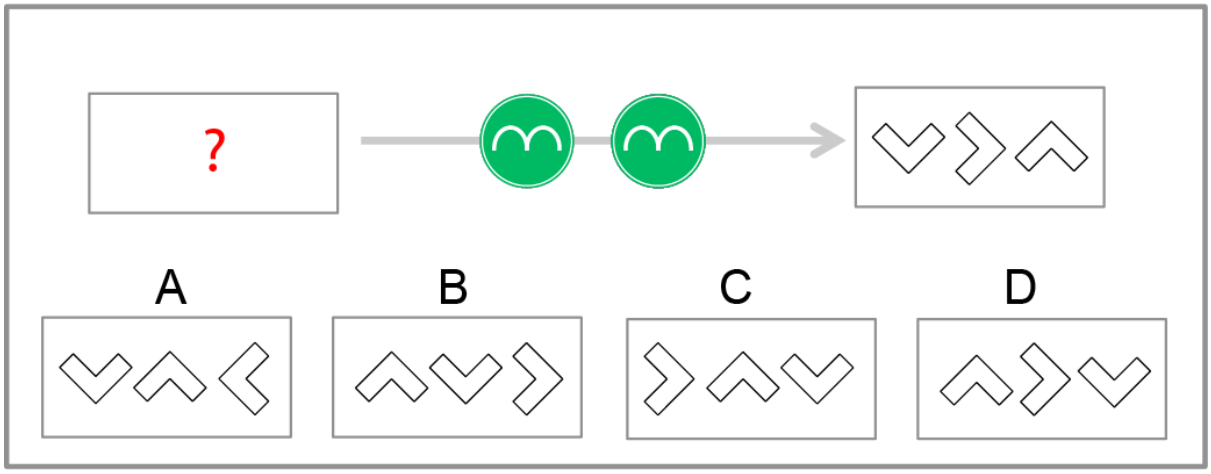

Which diagram replaces the question mark?

(A)
(B)
(C)
(D)

For personal use only. Unauthorised copying or distribution in printed, electronic, or any other form in whole or in part, is prohibited without prior written permission from AssessmentDay.
PROTECTED BY COPYSCAPE DO NOT COPY

**Q19**

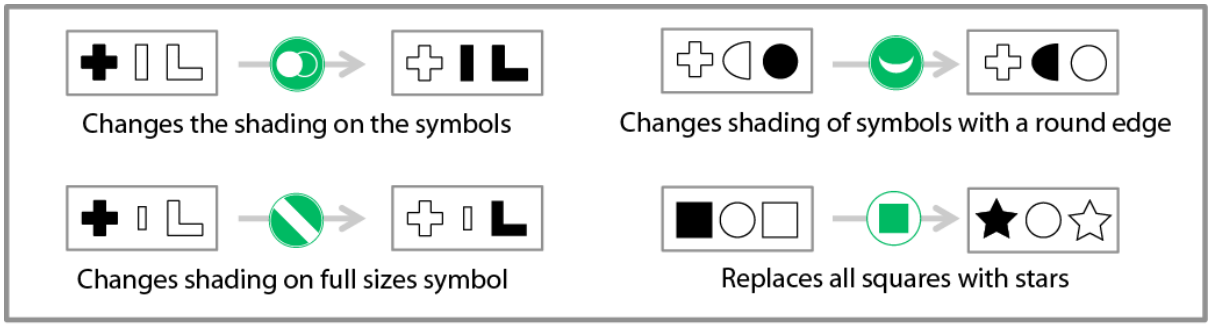

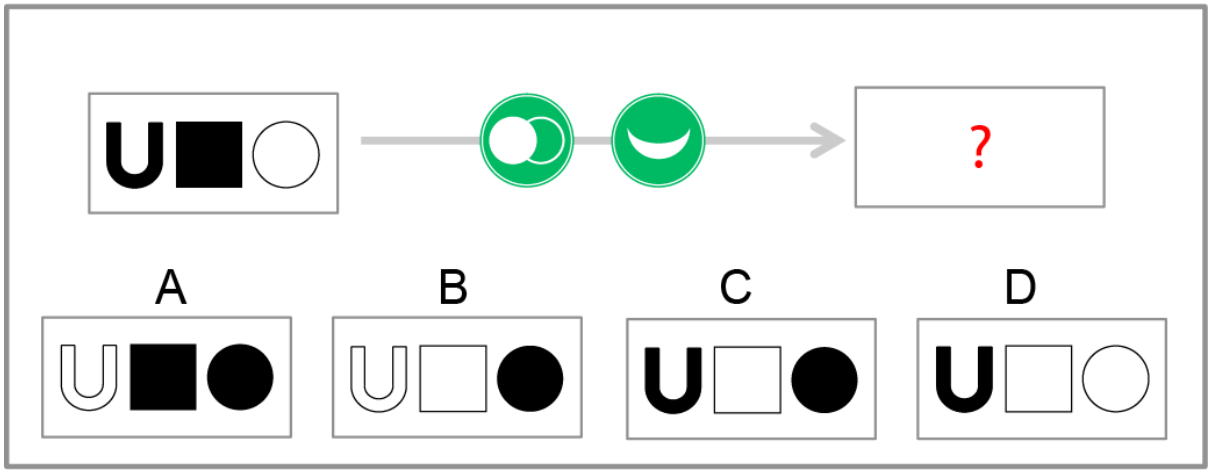

Which diagram replaces the question mark?

(A)
(B)
(C)
(D)

For personal use only. Unauthorised copying or distribution in printed, electronic, or any other form in whole or in part, is prohibited without prior written permission from AssessmentDay.
PROTECTED BY COPYSCAPE DO NOT COPY

**Q20** Which diagram replaces the question mark?

(A)
(B)
(C)
(D)

For personal use only. Unauthorised copying or distribution in printed, electronic, or any other form in whole or in part, is prohibited without prior written permission from AssessmentDay.
PROTECTED BY COPYSCAPE DO NOT COPY